Grade One Worksheet 1

1.

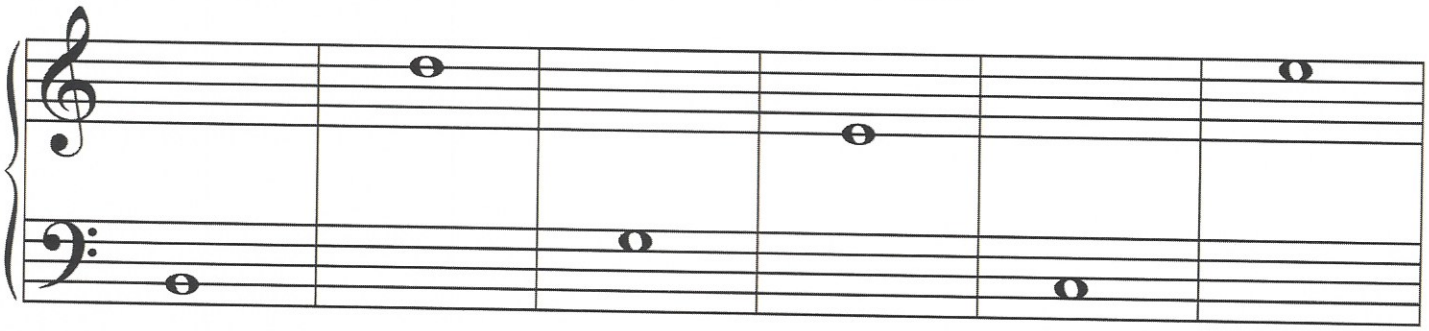

Write the names of the notes on the lines below the staff.

B D G E C E

2.

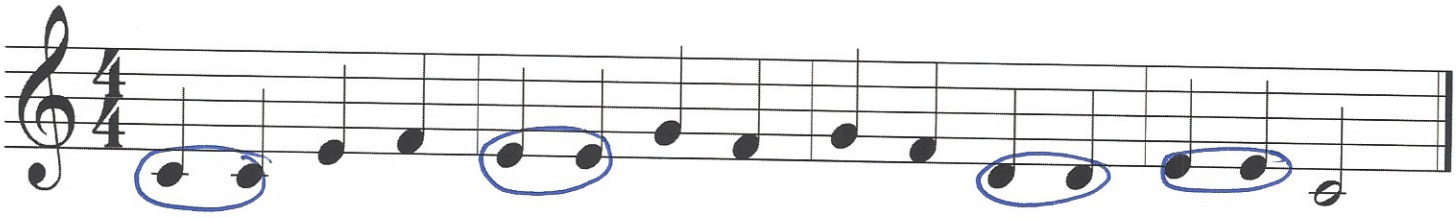

Circle the notes that repeat.

3.

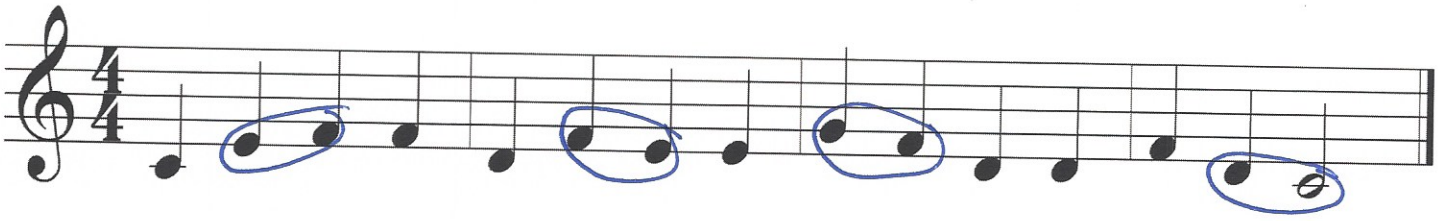

Circle the intervals of a 2nd (step).

4.

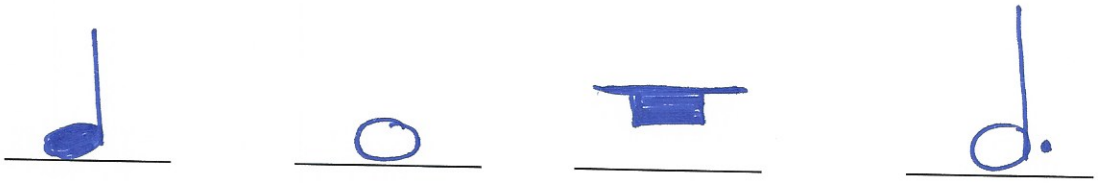

Draw the following notes.

Quarter note whole note half rest dotted half note

5.

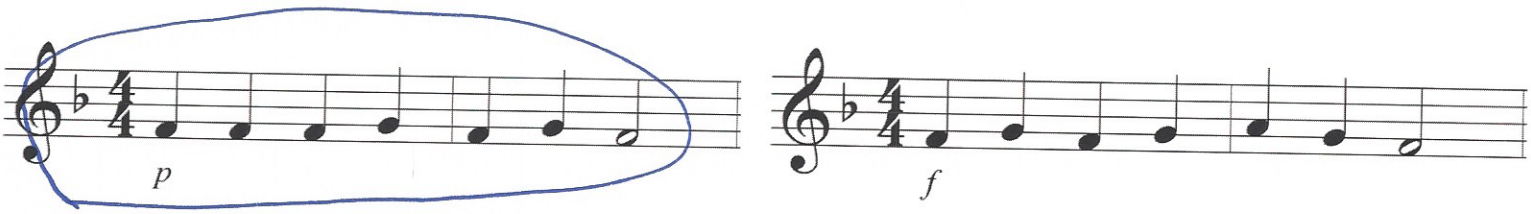

Circle the music example that should be played softly.

Grade One Worksheet 2

1.

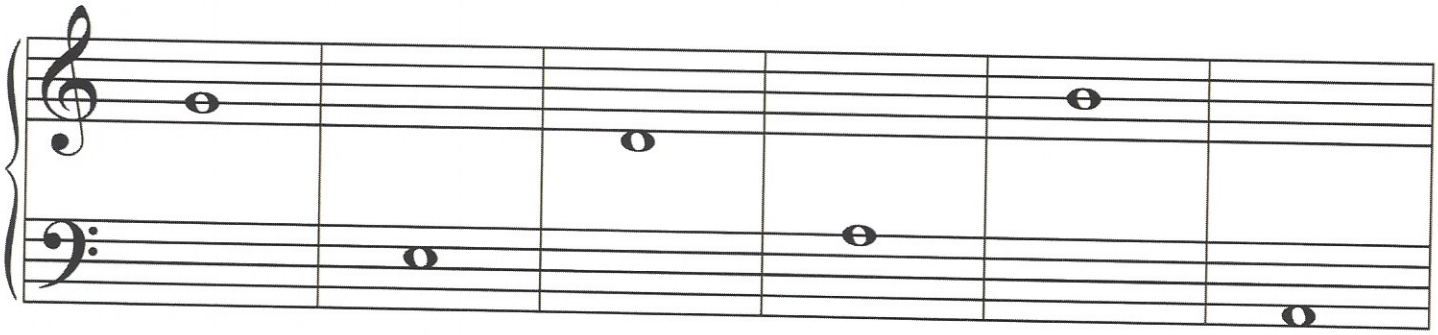

Write the names of the notes on the lines below the staff.

G E D A B A

2.

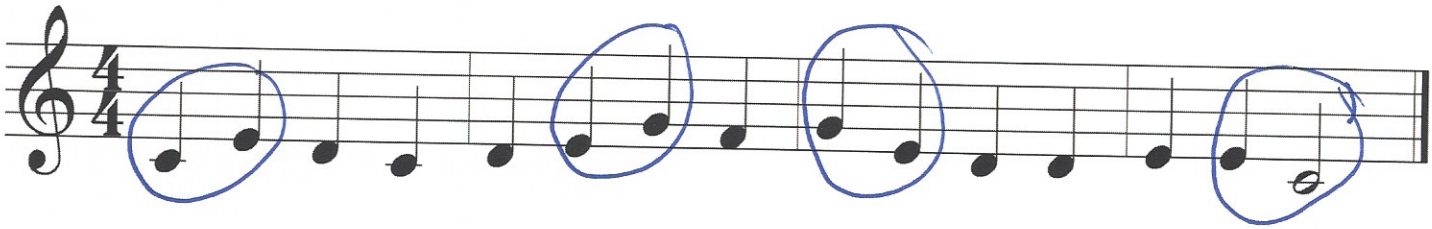

Circle the intervals of a 3rd (skip).

3. Draw the following notes.

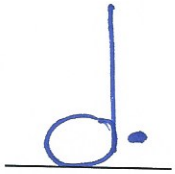

dotted half note

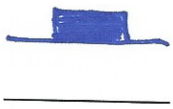

Half rest

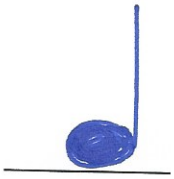

Quarter note

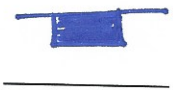

whole rest

4.

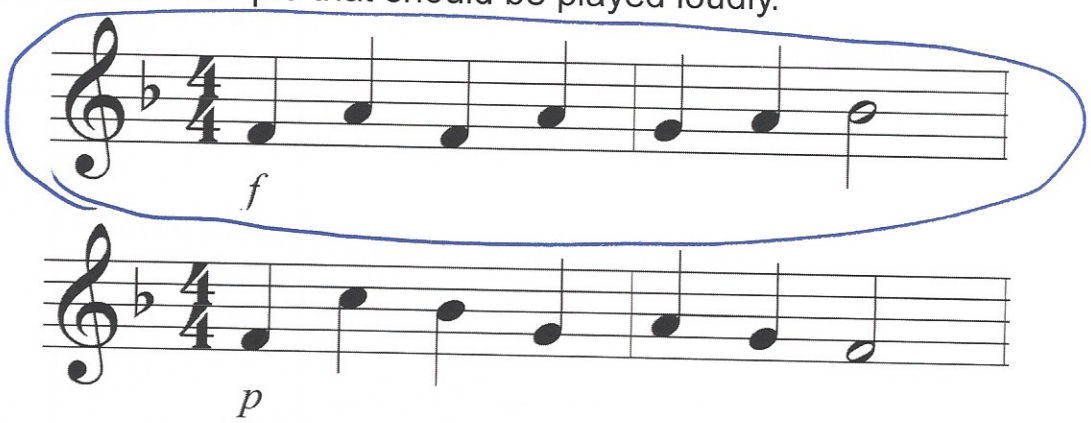

Circle the music example that should be played loudly.